ABC PLAYGROUND

Name:

Date:

Fraction of Shapes

Write the fraction for the shaded area of each shape.

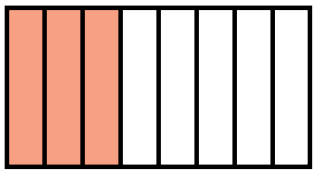

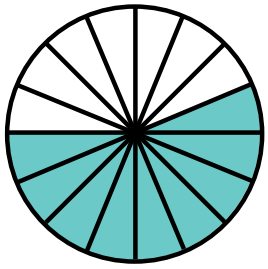

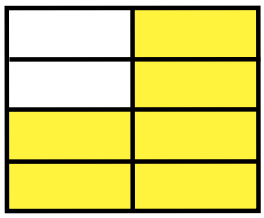

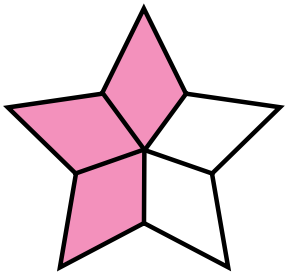

_____ _____ _____ _____

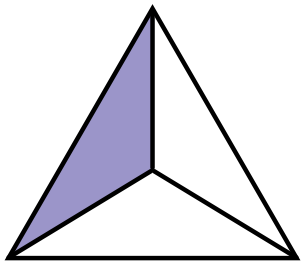

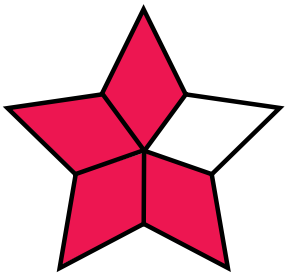

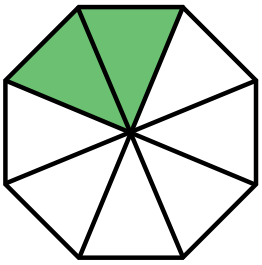

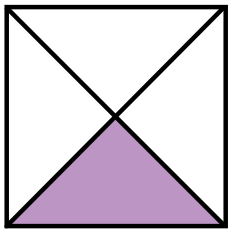

_____ _____ _____ _____

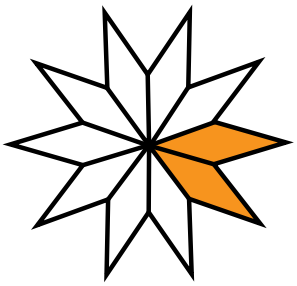

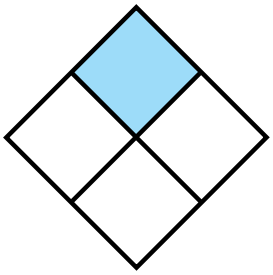

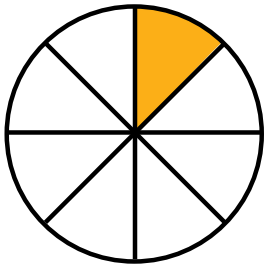

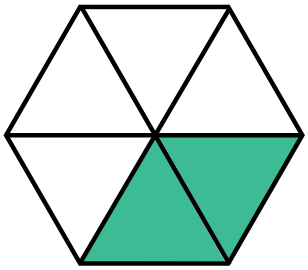

_____ _____ _____ _____

ABC PLAYGROUND

ANSWER KEY

Fraction of Shapes

Write the fraction for the shaded area of each shape.

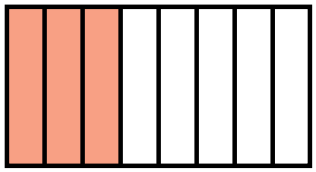

$\frac{3}{8}$

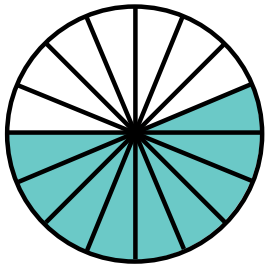

$\frac{9}{16}$

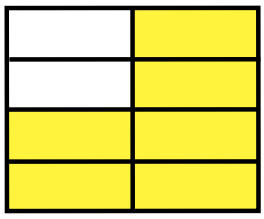

$\frac{6}{8}$ or $\frac{3}{4}$

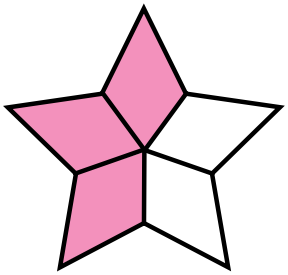

$\frac{3}{5}$

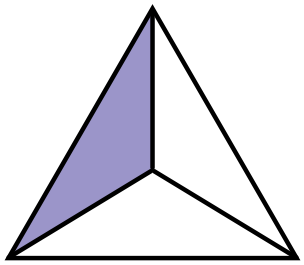

$\frac{1}{3}$

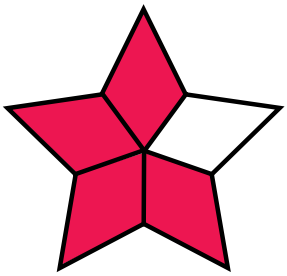

$\frac{4}{5}$

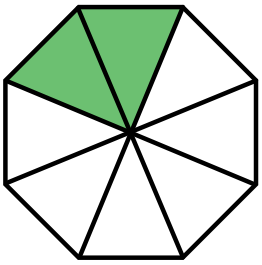

$\frac{2}{8}$ or $\frac{1}{4}$

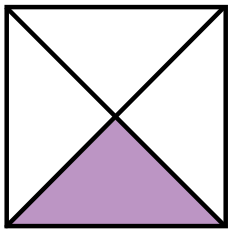

$\frac{1}{4}$

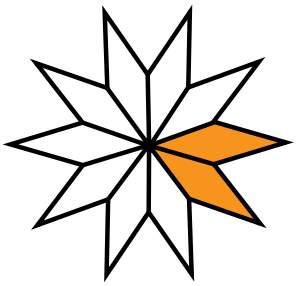

$\frac{5}{10}$ or $\frac{1}{2}$

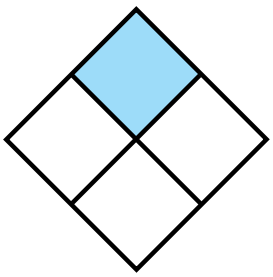

$\frac{1}{4}$

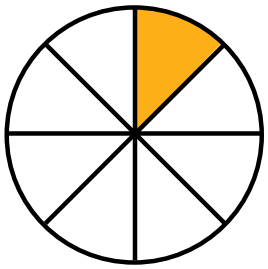

$\frac{1}{8}$

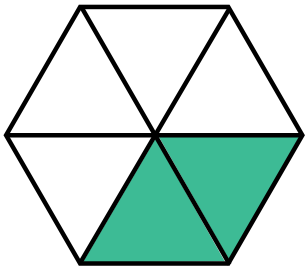

$\frac{2}{6}$ or $\frac{1}{3}$